Sri Guru Harkrishan Public School, Ludhiana.
Class- IV
Subject- English.

Read the passage carefully. Then answer the Questions Given Below.

Tom woke up in the middle of the night. It was very cold. Despite this, he pushed off his blanket and dragged himself to the frosty window which was partly open. Something had woken him up, but he was not quite sure what it was. He looked up at the moon and saw that the rain clouds from yesterday had all gone. But the wind was still howling through the trees. Then he saw them. Huddled in a nest, in the massive tree very close to his window, were a mother bird and three baby chicks. The delicate nest of woven twigs, straw, wool and grass, was swaying dangerously from side to side in the strong wind. As the nest swayed, the mother bird tried to calm her frightened babies. She chirped softly to them and spread her feathers out to keep them snug and warm. Just as he turned to climb back into bed, Tom heard a soft chirping. Looking down from his window, he saw another small chick, shivering with fear and cold, at the base of the tree.

(1) What did Tom see in the massive tree?
(2) How did the mother bird keep the babies snug and warm?
(3) Write True or False:-
(i) The story is set in the summer season. ( )
(ii) The ~~mother~~ nest was woven with twigs, straw, wool and grass. ( )
(4) Write form of verb:- Look, See.

Scanned with CamScanner

Q2. Fill in the blanks with the correct degree of adjectives given in brackets:-

(i) Mount Everest is the _____ mountain peak in the world. (high)

(ii) I wasn't feeling well yesterday, but I feel a bit _____ today. (good)

Q3. Rewrite the following sentences by using correct punctuation marks. (Capital letter, full stop, question mark, exclamation mark or comma)

(i) wow watching puss in Boots was real fun

(ii) may i borrow your book for a day

Q4 Fill in the blanks with the suitable prepositions given in the box.

with, on, into, at

(i) The magician pierced the sword _____ the box.

(ii) ~~Rohan~~ I always wake up _____ 6 a.m.

Q5 Rewrite the sentences in the Present Perfect Tense.

(i) The policeman arrest the criminals.

(ii) He goes to the party.

Q6 Rewrite each sentence in the Past Tense.

(i) We wash dad's car.

(ii) They walk to school.

Scanned with CamScanner

Q: Answer the following questions:-

a.) What did the giant see when he returned to his castle after seven years?
b) What did Lakshmibai's father encourage her to learn?
c.) What was the message sent by the emperor's father through Birbal?
d) According to the poet, who is the dearest mother?
e.) How did Birbal saved himself?

Word- Meanings:-

1. Crept
2. flung
3. adviser
4. Shabby
5. summoned
6. gladness
7. faults
8. inspires
9. thoughtful
10. sight.

—o—o—

Scanned with CamScanner

Writing assignment

CLASS-IV

1. Picture composition

2. Write a letter to your cousin to spend few days in your house during the Summer Vacations.

3. Write a paragraph on "The Teacher you like most". OR "A visit to a zoo".

4. Write an application to your Principal requesting him to issue a character certificate.

ENGLISH
CLASS-IV

1. Write a letter to your cousin to spend few days in your house during the summer vacation.

2. Write a paragraph on "The teacher you like the most" and "A visit to a zoo".

3. Write an application to your Principal requesting her to issue a character certificate

Scanned with CamScanner

Sri Guru Harkrishan Public school

December Exam,2022

Class-IV **Subject- English** **M.M.40**

A. Read the passage and answer the following questions:

At sunset Ram and Laxman come in a chariot with Vanar Sena. Ram shoots arrows at the effigies. The effigies catch fire and burn to ashes. Fireworks and crackers explode in the air. People in some areas of Rajasthan go to greet each other. Dussehra is a symbol of the victory of good over evil.

1. How did Ram and Lakshman come? (1)
2. Who comes with Ram and Laxman? (1)
3. Who shoots effigies? (1)
4. What happens after shooting the arrows? (1)
5. What is Dussehra a symbol of? (1)

B. Read the extract and answer the following questions: **(3)**

A mother is one who understand the things
you say and do, who always overlooks
your faults and sees the best in you.

1. Write name of the poem and the poet?
2. Write meaning of the word 'faults'.
3. What does a mother understand about her child?

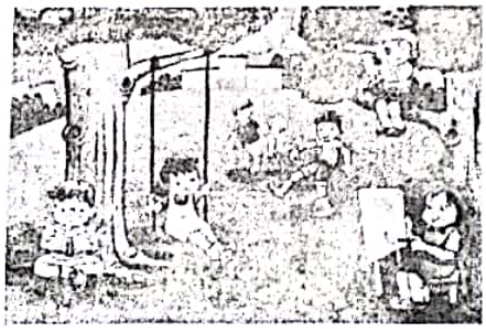

C. Look at the picture carefully and write sentences on it. (4)

D.. Write a paragraph on 'School Library'. **(4)**

4. Do as directed (2)

I. Rahul …… the toss.(win) Present perfect tense
II . Children …….. all the glass. (break) past perfect tense

5. Fill in the blanks with suitable conjunction:- **(3)**

This is an expensive…….. useful book.
It started raining …… I did not go to the market.
Work hard…… you will fail.

6. Fill in the blanks with suitable prepositions. **(3)**

1. What are you doing……. Sunday?
2. I will call you ……. 1 p.m.
3. They are hiding …… the door.

7. Write meanings of the following words.(Do any 3) **(3)**

Scanned with CamScanner

1.Summoned

2.Wicked

3.Unfortunately

4.Sight

5.Delight

8. Choose the correct option.

1. The childhood name of Rani Lakshmibai was (1)
   a) Mani karnika
   b) Mani
   c) Mannika

2. The emperor's barber was jealous of (1)

a) The emperor's father
a) Birbal
b) The emperor

3. The giant had gone to stay with his friend and returned after (1)

a) a year
b) Seven years
c) Ten years

9. Long question

Read the following sentences and answer the questions .

" I am so glad to hear that my father is fine".

a) Who said these words and to whom? (2)
b) Who brought the message? (1)
c) Where was the 'father' being referred to in the given sentence? (1)

10. Answer the following questions (Any three) (6)

1. When and where was Lakshmibai born?
2. Why was a little boy crying in one corner of the garden?
3. How did women support Lakshmibai to fight the British?
4. Why did the emperor's father send Birbal back from heaven?
5. What were the two conditions that describe to be fulfilled before he left for heaven?

****

Scanned with CamScanner

Assignment Class - IV Punjabi M.M. 20.

ਪ੍ਰਸ਼ਨ 1. ਹੇਠ ਲਿਖੇ ਪ੍ਰਸ਼ਨਾਂ ਦੇ ਉੱਤਰ ਇਕ ਜਾਂ ਦੋ ਸ਼ਬਦਾਂ ਵਿੱਚ ਦਿਉ ਦਿਉ (5)

(1) ਗੀਤ ਨੂੰ ਕਿਹੜਾਂ ਨਾਮ ਸਵਾਧਕ ਕੀਤਾ ?
2) ਸਮੀਰ ਤੇ ਇਹੇ ਰੋਗ ਨੂੰ ਕੀ ਪਸੰਦ ਸੀ ?
3) ਅਸੀਂ ਸੁਰਤੀਆਂ ਤੇ ਚੰਗਾ ਚੀਜ਼ਾਂ ਨੂੰ ਕਿਹੜਾ ਰੂਪ ਦੇਸਕਦੇਂ ?
4) ਦੇਵੀ ਦਾ ਪੁਤਰ ਨਾਂ ਕੀ ਸੀ ?
5) ਸੁਲਤਾਨ ਪੁਰ ਲੋਧੀ ਵਿੱਚ ਕਿਹੜੇ ਧਰਮ ਦੀ ਜ਼ਮੀਰ ਮਿਟੀ ਸੀ ?

ਪ੍ਰਸ਼ਨ 2. ਹੇਠ ਲਿਖੇ ਪ੍ਰਸ਼ਨਾਂ ਦੇ ਉੱਤਰ ਦੋ ਜਾਂ ਤਿੰਨ ਸਤਰਾਂ ਵਿੱਚ ਲਿਖੋ। (10)

1. ਸੁਲਤਾਨਪੁਰ ਲੋਧੀ ਦਾ ਪਾਣੀ ਕਾਹਦੇ ਸੀ ?
2) ਰਾਵੀ ਦੇਈ ਨੂੰ ਸਾਫ਼ ਕਰਨ ਦਾ ਕੰਮ ਕਿਸ ਨੇ ਕੀਤਾ ?
3) ਘਰ ਦੇ ਮੋਢੇ ਜਾਂ ਛੰਨ ਤੇ ਕੀ ਲਿਖ ਕੀਤਾ ਹੈ ?
4. ਇਹੇ ਨੇ ਸਮੀਰ ਨੂੰ ਕਿਹੜਾ ਕੰਮਕਰ ਕਰਾਉਣ ਲਈ ਕਹੀ ਸੀ ?
5) ਚੌਤਿਆਂ ਦੀ ਪੱਟ ਨੂੰ ਗੀਤੀ ਦਾ ਕਿਸ ਤੇ ਅਸਰ ਪਵੇਗਾ ?

ਪ੍ਰਸ਼ਨ 3. ਹਾਰ ਚੜਾਉ - 1. ਯਾਰ (2)
2. ਸਿਕਾਰ

ਪ੍ਰਸ਼ਨ 4. ਸੁੱਪ ਕਰਕੇ ਲਿਖੋ - 1. ਗਿਰਤੀ (3)
2. ਪਾਟ
3. ਪੈਰ
4. ਇਰਾਦਾ
5. ਸੁੱਟੀਆਂ
(6) ਉਰਾਹਾ

Scanned with CamScanner

Assignment Class- IV Punjabi M.M. 20.

1. ਕਿਹੜੇ ਵਰਣ (3)

1. ਚਿੜਾ	4. ਮੋਰ
2. ਤਾਰਾ	5. ਸਰਾ
3. ਚਿੱਤਰ	6. ਸਾਰੂਗ

2. ਹਰਫ਼ ਵਰਣ (3)

1. ਪੁਰਜ਼	4. ਕੇਹੀ
2. ਚਿੱਠੀ	5. ਕਲਮ
3. ਮੱਖ	6 ਪੱਤ

3) ਹੇਠਾਂ ਅਖਰਾਂ ਦੇ ਕੀ ਕਿਹੜ ਅਖਰ (5)

1. ਕਿਸੇ ਵਸਤੂ ਦਿਨ ਕੰਮ ਕਰਦਾ
2. ਮੇਰੇ ਦੇ ਗਲਿਏ ਚਹਾਉਣ ਵਾਲਾ -
3. ਕੱਕੜ ਦਾ ਕੰਮ ਕਰਨ ਵਾਲਾ -
4. ਕੋ ਗਧ ਨੂੰ ਮੇਲਦਾ ਹੈ -
5. ਰਾਗੀ ਕਿਸਦ ਵਾਲ -

4) ਦਿਤੇ ਅਖਰ ਦਾ ਮਿਲਾਨ ਕਰੋ (2)

1.	ਉੱਤਰ -	ਦਿਨ
2.	ਅਮਰ	ਨੀਵਾਂ
3.	ਅੰਦਰ	ਹੇਠਾਂ
4	ਰਾਤ	ਦਾਤ

5) ~~ਅਖਰਾਂ~~ ਉਲਟ ਮਿਲਾਨ ਕਰੋ

1.	ਦਾਦੀ	ਤਤੀਰੀ
2.	ਨਾਨੀ	ਦੇਖੋ
3.	ਮਾਮੀ	ਪੈਤੀ
4.	ਤੁਮਾ	ਤੇਦੀ

6) ਆਪਣੇ ਕਮਰੇ ਦਾਰੇ ਚੀਜ਼ਾਂ ਨਾਉਂ ਅਖਰਾਂ ਵਿਚ ਲਿਖੋ (5)

Scanned with CamScanner

Sri Guru Harkrishan public school

Class -- 4th paper -- pbi December 2022. MM 40

ਅਣਡਿੱਠਾ ਪੈਰ੍ਹਾ (4)

ਸਿੱਖ ਜਗਤ ਵਿੱਚ ਬੀਬੀ ਭਾਨੀ ਜੀ ਦਾ ਨਾਂ ਬੜੇ ਮਾਣ ਸਤਿਕਾਰ ਨਾਲ ਲਿਆ ਜਾਂਦਾ ਹੈ। ਬੀਬੀ ਭਾਨੀ ਜੀ ਮਮਤਾ ਦੀ ਮੂਰਤ ਸਨ।ਉਹ ਸ੍ਰੀ ਗੁਰੂ ਅਮਰਦਾਸ ਜੀ ਦੀ ਸਪੁੱਤਰੀ ਸਨ।ਉਹਨਾਂ ਦਾ ਵਿਆਹ ਭਾਈ ਜੇਠਾ ਜੀ ਨਾਲ ਹੋਇਆ। ਬੀਬੀ ਭਾਨੀ ਜੀ ਨੇ ਤਿੰਨ ਸਪੁੱਤਰਾਂ ਨੂੰ ਜਨਮ ਦਿੱਤਾ। ਉਹਨਾਂ ਦੇ ਛੋਟੇ ਸਪੁੱਤਰ ਸ੍ਰੀ ਗੁਰੂ ਅਰਜਨ ਦੇਵ ਜੀ ਪੰਜਵੇਂ ਗੁਰੂ ਦੇ ਨਾਂ ਨਾਲ ਪ੍ਰਸਿੱਧ ਹੋਏ।

ਅਭਿਆਸ

ਪ੍ਰਸ਼ਨ - ਸਿੱਖ ਜਗਤ ਵਿੱਚ ਕਿਸ ਦਾ ਨਾਂ ਬੜੇ ਮਾਣ ਸਤਿਕਾਰ ਨਾਲ ਲਿਆ ਜਾਂਦਾ ਹੈ ?

ਪ੍ਰਸ਼ਨ - ਬੀਬੀ ਭਾਨੀ ਜੀ ਕਿਸ ਦੀ ਮੂਰਤ ਸਨ ?

ਪ੍ਰਸ਼ਨ - ਬੀਬੀ ਭਾਨੀ ਜੀ ਦਾ ਵਿਆਹ ਕਿਸ ਨਾਲ ਹੋਇਆ ?

ਪ੍ਰਸ਼ਨ - ਬੀਬੀ ਭਾਨੀ ਜੀ ਦੇ ਕਿੰਨੇ ਸਪੁੱਤਰ ਸਨ ?

ਪ੍ਰਸ਼ਨ 2 ਸ੍ਰੀ ਗੁਰੂ ਨਾਨਕ ਦੇਵ ਜੀ ਜਾਂ ਗਾਂ ਦਾ ਲੇਖ ਲਿਖੋ ।(5)

ਪ੍ਰਸ਼ਨ 3 ਜੁਰਮਾਨਾ ਮਾਫ਼ੀ ਦੀ ਅਰਜੀ ਜਾਂ ਏਕਤਾ ਵਿੱਚ ਬਲ ਹੈ ਕਹਾਣੀ ਲਿਖੋ। (5)

ਪ੍ਰਸ਼ਨ 4 (ੳ) ਲਿੰਗ ਬਦਲੋ-ਮੋਰ, ਪਾਠਕ, ਗਿੱਦੜ, ਸਰਦਾਰ (2)

(ਅ) ਵਚਨ ਬਦਲੋ - ਜਮਾਤ, ਚੇਲਾ, ਬੰਚਾ, ਕੱਪੜਾ (2)

(ੲ) ਵਿਰੋਧੀ ਸ਼ਬਦ - ਗਰਮੀ, ਸਹੀ, ਮੋਟਾ, ਦਿਨ, ਛੋਟਾ (2)

(ਸ) ਸਮਾਸੀ ਸ਼ਬਦ - (1)

1 ਦਿਨ ਅਤੇ ਵਾਰ

2 ਅੱਗੇ ਅਤੇ ਪਿੱਛੇ

ਪ੍ਰਸ਼ਨ 5 ਬਹੁਤੇ ਸ਼ਬਦਾਂ ਦੀ ਥਾਂ ਇੱਕ ਸ਼ਬਦ ਲਿਖੋ । (2)

1 ਭਾਰਤ ਵਿੱਚ ਰਹਿਣ ਵਾਲਾ

2 ਪਿਤਾ ਦਾ ਪਿਤਾ

ਪ੍ਰਸ਼ਨ 6 ਮੁਹਾਵਰਿਆਂ ਨੂੰ ਮੇਲ ਮਿਲਾਉ (2)

1 ਖੁੰਭ ਠੱਪਣਾ ਮਿਲ ਕੇ ਰਹਿਣਾ

2 ਸਿਰ ਫੇਰਨਾ ਮਦਦ ਕਰਨੀ

3 ਹੱਥ ਵਟਾਉਣਾ ਬਹੁਤ ਕੁੱਟਣਾ

4 ਖੰਡ ਖੀਰ ਹੋਣਾ ਨਾਂਹ ਕਰਨੀ

ਪ੍ਰਸ਼ਨ 7 ਛੋਟੇ ਪ੍ਰਸ਼ਨ:- (3)

1 ਦੇਬੀ ਕਿਹੜੀ ਜਮਾਤ ਵਿੱਚ ਪੜ੍ਹਦਾ ਸੀ ?

2 ਡਿਸਕਵਰੀ ਚੈਨਲ ਉੱਤੇ ਕਿਸ ਬਾਰੇ ਪ੍ਰੋਗਰਾਮ ਚਲ ਰਿਹਾ ਸੀ ?

3 ਅਧਿਆਪਕ ਜੀ ਨੇ ਬੱਚਿਆਂ ਨੂੰ ਘਰ ਜਾ ਕੇ ਕੀ ਇੱਕਠਾ ਕਰਨ ਲਈ ਕਿਹਾ ?

ਪ੍ਰਸ਼ਨ 8 ਵੱਡੇ ਪ੍ਰਸ਼ਨ:-(8)

1 ਸੁਲਤਾਨਪੁਰ ਲੋਧੀ ਵਿੱਚ ਕਿਹੜੇ ਧਰਮ ਦੀ ਯੂਨੀਵਰਸਿਟੀ ਸੀ ?

2 ਸਾਰੇ ਵੱਡੇ ਛੋਟੇ ਮਾਤਾ ਜੀ ਨੂੰ ਕੀ ਸੁਣਾਉਣ ਲਈ ਆਖਦੇ ਸਨ ?

3 ਅਸੀਂ ਵਸਤੂਆਂ ਨੂੰ ਕੀ ਕਹਿ ਕੇ ਸੁੱਟ ਦਿੰਦੇ ਹਾਂ?

4 ਕੁਦਰਤ ਦਾ ਸੰਤੁਲਨ ਵਿਗੜਨ ਨਾਲ ਵਧੇਰੇ ਨੁਕਸਾਨ ਕਿਸ ਨੂੰ ਹੋਵੇਗਾ ?

5 ਰੂਬੀ ਅਤੇ ਸੋਨੂੰ ਕਿੱਥੇ ਖੇਡ ਰਹੇ ਸਨ ਅਤੇ ਉਹਨਾਂ ਨੂੰ ਕੀ ਮਿਲਿਆ ?

ਪ੍ਰਸ਼ਨ 9 ਬਹੁ ਵਿਕਲਪੀ ਪ੍ਰਸ਼ਨ:- (4)

1 ਰੂਬੀ ਨੇ ਪਾਰਕ ਵਿੱਚ ਕੀ ਦੇਖਿਆ ?

ਤੋਤਾ ( ) ਕਤੂਰਾ( ) ਮੋਰ ( ) ਬਿੱਲਾ( )

2 ਅਧਿਆਪਕ ਕੋਲੋਂ ਕਿਸ ਨੇ ਪ੍ਰਸ਼ਨ ਪੁਛਿੱਆ ਸੀ ?

ਰਿੰਕੀ ਨੇ ( ) ਵਿੱਕੀ ਨੇ ( )ਦੀਦੀ ਨੇ( ) ਰੂਬੀ ਨੇ ( )

3 ਵਿਹੜੇ ਵਿੱਚ ਬੈਠੀ ਔਰਤ ਸਭ ਨੂੰ ਕੀ ਕਹਿ ਰਹੀ ਸੀ ?

ਬੈਠੋ ਬਈ ( ) ਆਓ ਬਈ( ) ਗਾਓ ਬਈ ( ) ਜਾਓ ਬਈ( )

4 ਸ੍ਰੀ ਗੁਰੂ ਨਾਨਕ ਦੇਵ ਜੀ ਨੇ ਕਿਸ ਰੁੱਖ ਹੇਠਾਂ ਭਗਤੀ ਕੀਤੀ ਸੀ ?

ਪਿੱਪਲ( ) ਬੇਰੀ( ) ਨਿੰਮ ( ) ਕਿੱਕਰ ( )

Scanned with CamScanner

Sri Guru Harkishan Public School.
Class - IV
Subject - Hindi

Assignment - 2

(I) निम्नलिखित वाक्यों में संज्ञा शब्द छाँटें :-
1. हमारे देश का झंडा तिरंगा है।
2. सेना बहुत वीरता से लड़ी।
3. कुतुबमीनार दिल्ली में है।
4. बारिश बहुत तेज थी।
5. शालू की गुड़िया खो गई।

(II) सही विकल्प चुनें :-
1. मोर शब्द का स्त्रीलिंग है।
मोरनी ○ मोरा ○ मोरि ○
2. देवर शब्द का स्त्रीलिंग है।
देवरी ○ देवरानी ○ देवरि ○
3. केला शब्द का बहुवचन है।
केली ○ केले ○ केलीयां ○
4. रानी शब्द का बहुवचन है।
रानीयों ○ रानियाँ ○ रानीयाँ ○
5. दिन शब्द का विलोम शब्द है।
सुबह ○ रात ○ प्रातः ○

(III) निम्नलिखित मुहावरों के अर्थ लिखें :-
चंपत होना, अंत भला तो सब भला, राहत की साँस लेना, आँखों का तारा, ईद का चाँद होना।

Scanned with CamScanner

SGHPS CONTINU
Roll No. _____
Date_____
Sheet No._____
Invigilator's Sign

(IV) निम्नलिखित अनेक शब्दों के लिए एक शब्द लिखे

1. जिसका अंत न हो –
2. कविता लिखने वाला –
3. साथ पढ़ने वाला –
4. जिसके माता–पिता न हो –
5. सदा सच बोलने वाला –

Scanned with CamScanner

Sri Guru Harkishan Public School.
Class – IV
Subject – Hindi

Assignment – 1

(I) निम्नलिखित प्रश्नों के उत्तर दीजिए –

प्र. माँ रुनझुन को क्या समझाती थी?
प्र२. लट्टू बंदर रुनझुन को किस बात का फायदा उठा रहा था?
प्र३. गुब्बारे वाले का क्या नाम है?
प्र४. कवि गुब्बारों को सँभालकर छूने के लिए क्यों कह रहा है?
प्र५. बीरबल कैसे इंसान थे?

(II) निम्नलिखित पंक्तियाँ पूरी करो –

गुब्बारों का ---------,
--------- शमशीर।
हरे ----------,
रंगों ---------।

(III) निम्नलिखित सही वाक्यों के आगे (✓) और गलत वाक्यों के आगे (X) का चिह्न लगाओ –

1. बाल-बुद्धि के आगे किसी की नहीं चलती। ( )
2. अकबर एक मंत्री थे। ( )

(IV) निम्नलिखित शब्दों के अर्थ लिखें –

संकेत, फायदेमंद।

(V) निम्नलिखित शब्दों का वाक्यों में प्रयोग करें –

ढेर, गोल।

Scanned with CamScanner

श्री गुरु हरिकृष्ण पब्लिक स्कूल
कक्षा- चौथी
विषय -हिंदी।
कुल अंक -40

1.अपठित गद्यांश। (5)

शिमला हिमाचल प्रदेश की राजधानी है ।इस शहर को पहाड़ों की रानी के रूप में जाना जाता है ।जानते हो क्यों? क्योंकि यह हिमालय की वादियों में बसा एक खूबसूरत शहर है। इस शहर की खोज अंग्रेजों ने सन 1819 में की थी। शिमला ठंडी जलवायु तथा प्राकृतिक दृश्यों के लिए विख्यात है।शिमला के मध्य 'रिज' नामक एक बड़ा सा खुला मैदान है ,जहां से हिमालय पर्वत की श्रंखलाओ का सुंदर नजारा देखा जा सकता है। यहां प्रसिद्ध लक्कड़ बाजार भी है,जहां से लकड़ी से बने विभिन्न प्रकार का सजावटी सामान खरीदा जा सकता है।

निम्नलिखित प्रश्नों के उत्तर दीजिए-

1.शिमला किस प्रदेश की राजधानी है?
2.इस शहर को किस रूप में जाना जाता है?
3.रिज के समीप शिमला का कौन सा प्रसिद्ध बाजार है?
4.खाली स्थान-शहर के मध्य में ___ नामक एक बड़ा सा खुला मैदान है।
5.इस शहर की खोज अंग्रेजों ने सन् ___ मे की थी।

2.निबंध लिखे- मेरा प्रिय मित्र/ मेरी प्रिय सहेली (5)

या

कहानी लिखे लालची कुत्ता।

3.निम्नलिखित प्रश्नों के उत्तर दीजिए- (3x2)

1.रुनझुन अपनी मां से क्या जिद करती थी?
2.कवि गुब्बारों को किस प्रकार उछालने के लिए कह रहा है?
3.अकबर अपने नौ मुख्यमंत्रियों को क्या कहकर बुलाते थे?
4.शब्दार्थ- फटना, दरबार । (2)
5.लिंग बदलो- श्रीमान चोर भाई । (3)
6.वचन बदलो- मेला, माता, रानी । (3)
7.विलोम शब्द- खरीदना , प्रशन, दिन । (3)
8.गिनती को हिंदी में लिखें- (2)
26 ___ 30____
9.सही उत्तर पर सही का चिन्ह लगाओ- (3)
1.सुजान हाथी दादा कौन थे?
मिस्त्री डॉक्टर अध्यापक
2.शमशेर क्या लेकर आया है?
पतंगे गुब्बारे खिलौने
3.बीरबल ने अकबर से लौटे में क्या डालने को कहा?
हाथी बिल्ली बंदर
10.अनेक शब्दों के लिए एक शब्द- (3)
1.जो काम से जी चुराए____
2.जो बगीचे की देखभाल करता हो____
3.लालच करने वाला_____
11.जुर्माना माफी के लिए पत्र लिखें। (5)

Scanned with CamScanner

Class 4th

Assignment-1 Subject-Maths M.M-20

① Arrange in Columns and add (5)

(a) 0.7 + 0.8
(b) 6.47 + 3.33
(c) 9.25 + 9.85
(d) 2.4 + 5.7
(e) 1.9 + 3.46

2) Arrange in Columns and Subtract (5)
(a) 9.09 - 4.05
(b) 0.8 - 0.3
(c) 1.01 - 0.4
(d) 1.65 - 0.97
(e) Subtract 34845 from 54326

(3) Multiply (2)

(a) 2345 x 38
(b) 1004 x 92

(4) Divide (2)
(a) 9987 ÷ 6
(b) 8004 ÷ 7

(5) Convert into centimetres (cm) (2)
(a) 19 m 1 cm
(b) 17 m

(6) Convert into metres (m) (2)
(a) 9 km 950 m
(b) 7 km

(7) Convert Unlike decimals to like decimals (2)
(a) 5.46, 9.1, 99.009
(b) 80.1, 8.01, 1.008

Scanned with CamScanner

Class 4th

Assignment - 2 Subject - Maths M.M-20

(1) Convert into grams (2)
(a) 3 kg (b) 19 kg 15 g

(2) Convert into Kilograms and grams (2)
(a) 4000 g (b) 2075 g.

(3) Convert into millilitres (2)
(a) 15 litres (b) 16 l 25 ml

(4) Solve (2)
a) 10 m 31 cm + 123 m 75 cm + 9 m 5 cm
(b) 50 g 15 mg + 250 g 45 mg + 900 g 10 mg

5) Subtract (2)
(a) 281 l 900 ml from 692 l 750 ml
(b) 571 km 296 ml from 892 ml

(6) Multiply (2)
a) 250 g × 18
(b) 200 ml × 25

(7) Divide (2)
(a) 750 km ÷ 3
(b) 1 kg ÷ 4

(8)

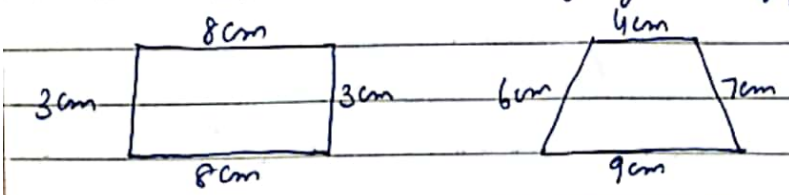

Find the Perimeter of given figure (2)

(9) Find the Perimeter of Rectangle with (2)
(a) l = 5 cm b = 4 cm (b) l = 10 cm b = 3 cm
(b) Find the Perimeter of squares whose sides measure (2)
(a) 8 cm (b) 6 cm

Scanned with CamScanner

Sri Guru Harkrishan Public School, Dugri Road, Ludhiana

December Exams – 2022

Paper- Mathematics

Class 4th

MM- 40

PART - A

(1×6=6)

1. Which is greater 0.4 or 0.5
2. A) 1 metre= __ cm
   B) 1 km = __ metre
3. 100 m × 5 = __
4. Perimeter of square = __
5. Write equivalent decimal of : 0.6 = 0.60 = __
6. Write the next two decimals : 0.4, 0.5, 0.6, __, __

PART – B

(2×5=10)

1. Write as decimals : a) three tenth b) three point zero nine four
2. Convert into centimetres : 3 metres
3. Write the decimal for the following : $8 + \frac{1}{10} + \frac{6}{100} + \frac{3}{1000}$
4. Solve the following :
   a) 2.6 + 4.1 b) 9.0 – 3.8
5. Name the angles:

a) 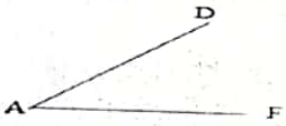

b) 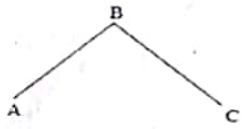

PART – C

(3×4= 12)

1. Write the following as ascending order:
   3.45, 3.44, 6.28, 6.82
2. Draw the line segments of given length:
   a) AB = 7 cm b) PQ = 5 cm
3. Convert the following fractions into decimals
   a) $\frac{7}{10}$ b) $\frac{8}{1000}$
4. Name the sides and vertices of the given figures :

Scanned with CamScanner

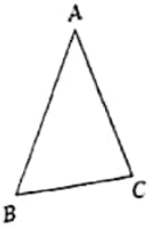

a)

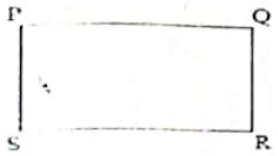

b)

PART – D (4×3=12)

1. Convert into grams: 9 Kg 279 g
2. Identify the types of angles :

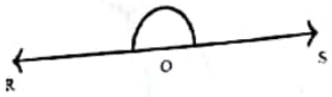

a)

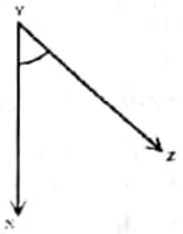

b)

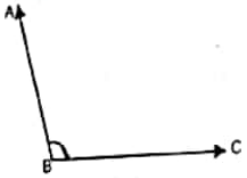

c)

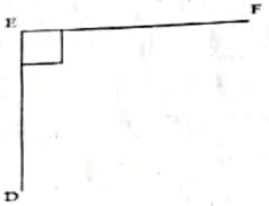

d)

3.

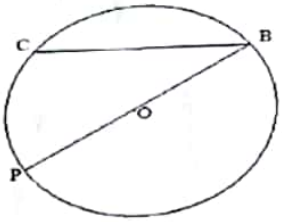

Name the following in the given circle

1. Centre
2. Radius
3. Diameter
4. Points on the circle

Scanned with CamScanner

(Shri Guru Harkrishan Public School)

Class-IV

Sub-Science (MM-20)

Assignment-1

Q-1 Define Force.

Q-2 What is a simple machine? Name five main simple machines and draw them.

Q-3 What is matter? How many state of matter are, draw diagram, three states of matter?

Q-4 What do you mean by first aid? Name the things are in the first aid box draw diagram also. (8)

Q-5 Unscramble the following words with the help of clues given below-

1. An example of a wedge-

1. IKEFN- _____

2. The Force by which every object falls down.

IVGYRAT- _____ (2)

Q-6 Spot the odd one out giving reason.

1. Seesaw, pulley, Bottle opener, Nut crackes
2. Sun, Wind, Water, Turbine
3. Force, work, Time, Energy
4. Wheel and axle, Inclined plane, Railway Engine, wedge. (4)

Q-7 Tick (✓) the correct word and cross (X) the wrong one

1. All our actions need energy/machine.
2. Force/speed is required to push or pull the objects.
3. Gravity/friction opposes the movement of a rolling ball. (4)
4. The energy of the sun is called atomic/solar Energy.

Q-8 Fill in the Blanks.

1. The ____ lies at the centre of the solar system (2)
2. All matters are made up of _____.

Scanned with CamScanner

(Shri Guru Harkrishan Public School)

Class-IV Sub-Science (MM-20)

Assignment-II

Q-I Fill in the blanks:-

(1) A dog bite can cause _____.

(2) Talking on a mobile phone should be avoided while _____ or _____ on the road.

(3) A _____ is a condition when the tissue around a joint are torn.

Q-II - Write (V) or (X) against the statement. (3)

(First-aid kit - Supplies)

1. BANDAGES	☐	6. ANTISEPTIC CREAM	☐
2. ALCOHAL	☐	7. SCISSOR	☐
3. PARACETAMOL	☐	8. COTTON	☐
4. MASK	☐	9. HOT PACK	☐
5. THERMOMETER	☐	10. GLOVES	☐

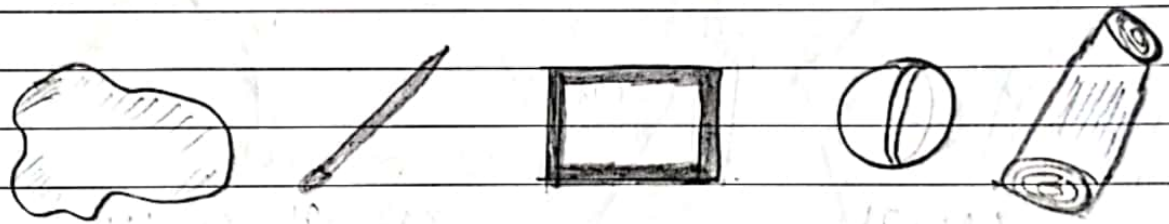

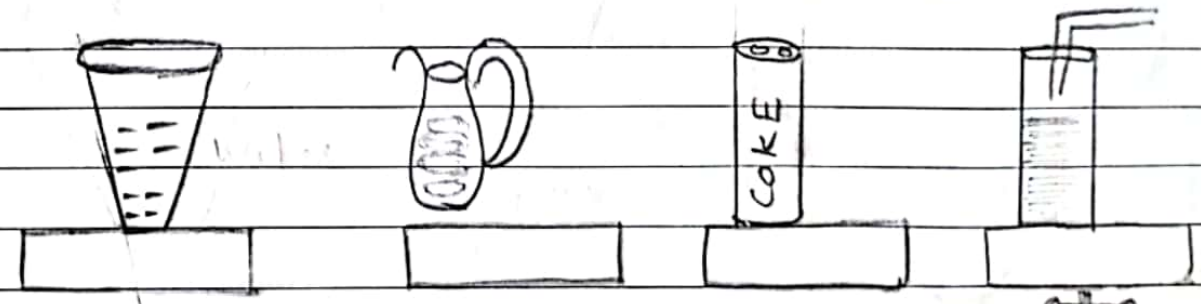

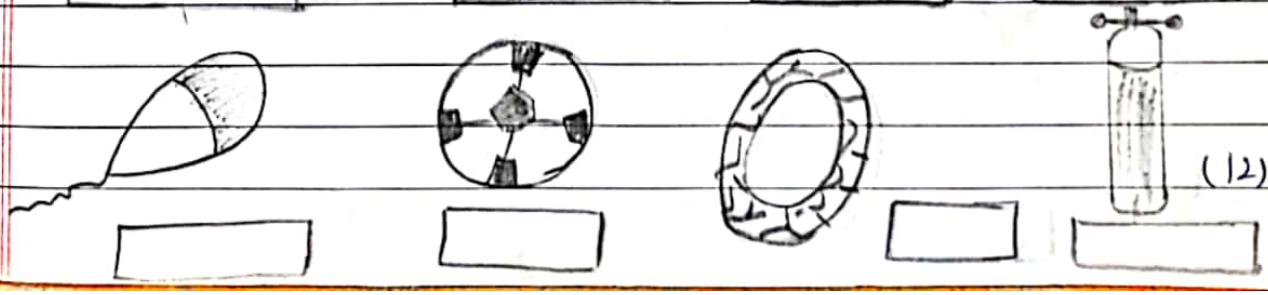

Q-III - Identify the objects. Solid, liquid, gas (5)

(12)

Scanned with CamScanner

Class-IV.
Sub- Science
Assignment-11

Q-IV Draw diagram of some simple machines used in our home.

Q-V. Fill in the blanks.

(1) The orange falling from the tree is _____ energy.

(2) An Inclined plane is a _____ machine.

(3) Any push or pull is _____. (3)

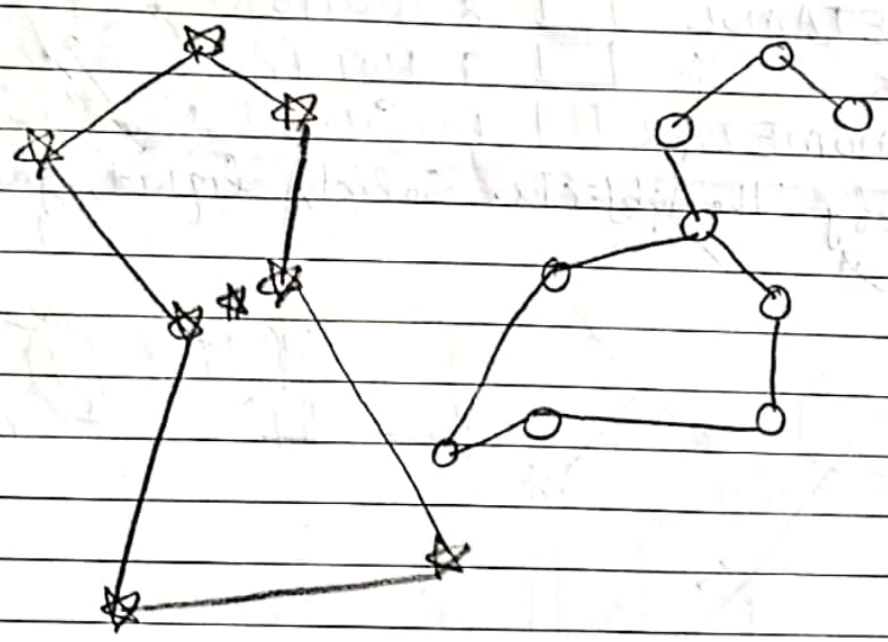

Q-VI ~~Name~~ What is Constellation?
Identify these Constellations and name them

(2)

Scanned with CamScanner

SRI GURU HARKRISHAN PUBLIC SCHOOL DUGRI ROAD, LUDHIANA
EXAMINATION Dec-2022

Class –IV **Paper – Science**

MM: 40

Q1 MCQ (multiple choice questions) **(3)**

1) Anything that occupy space and has mass is called
(a)Solid (b)Liquid (c)Gas (d)Matter

2)A group of stars with a definite pattern is called
(a)Satellite (b)Star (c)Meteorite (d) Sub planet

3)The force acting on a moving ball is
(a)Muscular force (b) Magnetic force (c) Frictional force (d) Atomic force

Q2 Fill in the blanks **(3)**

1)Liver, Pulley are the examples of _____
2)The temperature of the Sun's surface is _____
3)The amount of space matter takes up is called its _____

Q3 Unscramble the jumbled words **(2)**

1)The most common kind of accident at home
LASFL

2)Type of fabric dangerous to wear in the kitchen
NONLY

Q4 Match the following **(5)**

1.The centre of the Solar System	-	Great Bear
2.The brightest planet	-	Apple
3.A man-made Satellite	-	Sun
4.The biggest planet	-	Venus
5.A constellation	-	Jupiter

Q5 Very Short Q/Ans **(10)**

1)Why is it dangerous to wear nylon clothes in the kitchen?
2)Define matter
3)Name a common liquid without which life on the earth is impossible
4)Name the natural satellite of the Earth
5)Why do solids have definite shape?

Q6 Short Q/Ans **(12)**

1)Name the items to kept in the first-aid box? Draw diagram of first-aid box
2)What are the various sources of energy?
3)Name some simple machines
4)Define force

Q7Long Q/Ans (Do any one) **(5)**

1)Name the planets of the Solar System according to their distance from the Sun
2)Name three states of matter. Show molecular arrangement of three states of matter

Scanned with CamScanner

Sri Guru Harkrishan Public School.

Class - IV

Subject - Social Studies

Assignment-1

Answer the following questions-

Q1. In which state is Kolar gold mines?

Q2. Which is the hardest mineral?

Q3. Which metal is extracted from bauxite?

Q4. Where is copper found?

Q5. Write the full form of 'CNG'?

Q6. Which state is the leading producer of sugarcane in India?

Q7. Which city is the most populated city in India?

Q8. Which are the most important natural resources?

Q9. Where is coal used for?

Q10. Where is petroleum found?

Scanned with CamScanner

Sri Guru Harkrishan Public School.
Class - IV
Subject - Social Studies.

Assignment - 2.

Answer the following questions:

Q1. What are fossil fuels?
Q2. Where is Iron used?
Q3. What are the main food crops of India?
Q4. Who are migrants?
Q5. Which problems are caused due to growing population?
Q6. Why is tea called the 'queen of beverages'?
Q7. In which states wheat is grown?
Q8. What steps have been taken by the government to solve the problems of people?
Q9. Which city is famous for its film industry?
Q10. Which state is sometimes called the 'land of spices'?

Scanned with CamScanner

Shri Guru Harkrishan Public School

Class- 4th Subject- S.S.T.

M.M-40

1.Tick(✓) write the correct answer(4)

1.Electric wires in our houses are made of
(a)Iron (b)Silver (c) Copper (d) Gold
2.Which crop grows well in black soil?
(a)Wheat (b) Rice (c) Cotton (d) Jute
3.Which is the most populated country in the world?
(a)India (b) China ©Russia (d) Brazil
4.Every __person in the world is an Indian.
(a)Second (b)third © fourth(d) sixth

2.Write True or False. (4)

1.A small family is a happy family__
2.Gold is an expensive metal__
3.Vegetable oils are used in machines__
4.Overpopulation causes many problems_

3.Fill in the blanks. (4)

1.____ is the main occupation of the people of India.
2.____animals are useful to us in many ways.
3.The growing population is the cause of many ____
4.___and ___ are used to plough fields.

4.Write two States where the following crops are grown on a large scale-(2)

1.Tea ___ ___
2.Sugarcane ___ ___

5.Name the following-. (2)

1.The second most populated country in the world____.
2.The most populated city in India____.

6.Answer the following questions. (4x1)

1.In which state is Kolar gold mines?
2.Which is the hardest mineral?
3.Which metal is extracted from bauxite?
4.Where is copper found?

7.Answer the following questions (5x3)

1.Where is coal used for?
2.What kind of climate does wheat crop require?
3.Which are the most important natural resources?
4.Who are migrants?
5.What are the main food crops of India?

8.Answer the following question. (5x1)

1.Differentiate between Rabi crops and kharif crops with examples

Or

What steps have been taken by the government to solve the problems of people?

Scanned with CamScanner

ASSIGNMENT - 1

CLASS - 4th

1.SHORT QUES/ ANS

1.What is the Internet?

2. What is the use of Internet

3. What is a Computer?

4.What is MS - Word?

5.What is MS - Paint?

2.

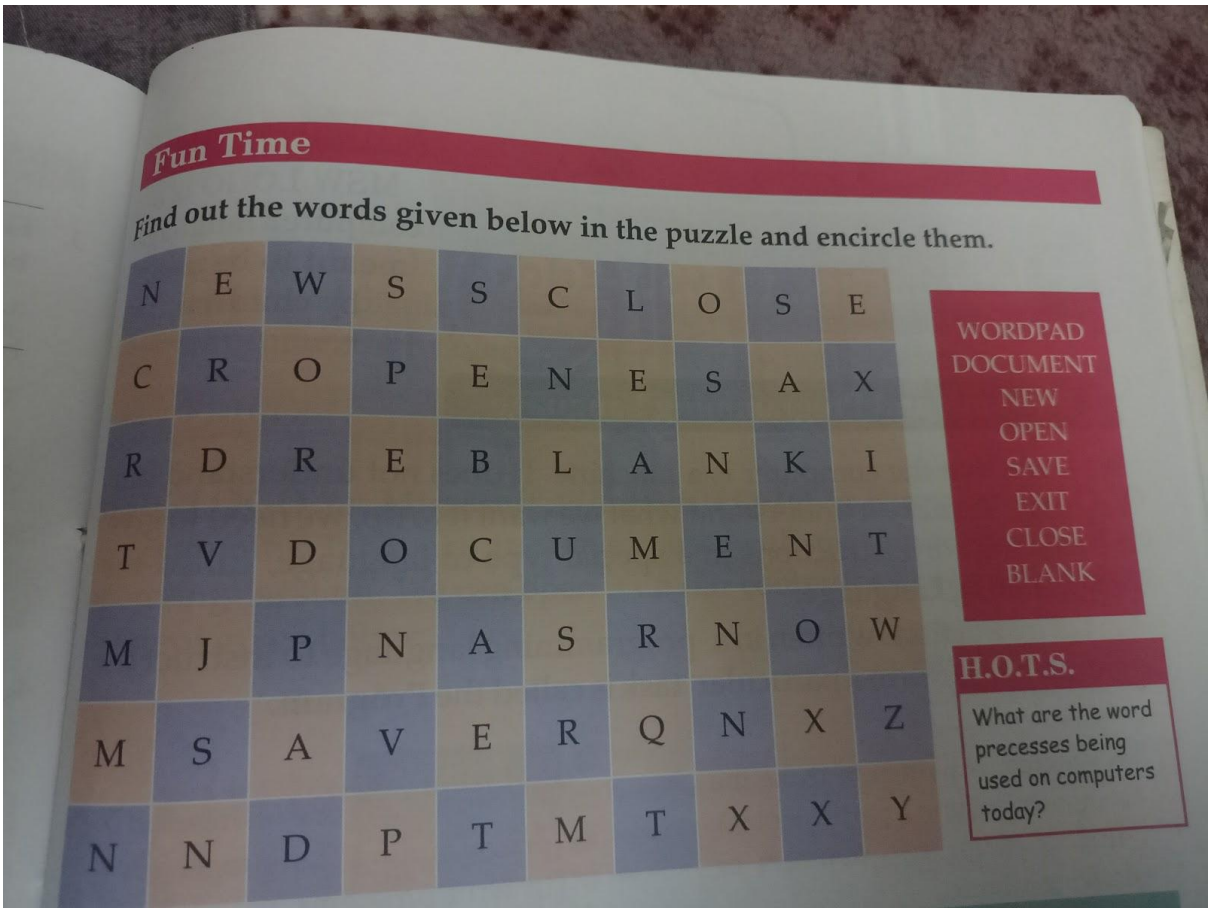

SOLVE THE GRID

Fun Time

Find out the words given below in the puzzle and encircle them.

N	E	W	S	S	C	L	O	S	E
C	R	O	P	E	N	E	S	A	X
R	D	R	E	B	L	A	N	K	I
T	V	D	O	C	U	M	E	N	T
M	J	P	N	A	S	R	N	O	W
M	S	A	V	E	R	Q	N	X	Z
N	N	D	P	T	M	T	X	X	Y

WORDPAD
DOCUMENT
NEW
OPEN
SAVE
EXIT
CLOSE
BLANK

H.O.T.S.

What are the word precesses being used on computers today?

3.WRITE THE VARIOUS USES OF INTERNET?

4.ABBREVIATIONS

1.WWW -

2.UPS -

3.CPU -

4. RAM-

<u>ASSIGNMENT - 2</u>

1.CHOOSE THE CORRECT OPTION

1.What is MS Word used for?

a.Design Texts b.Design Videos

2.Microsoft Word was released in which year?
a.1966 b.1983
3.Where is the Office Button located in MS Word?
a.Left upper b.right upper
4.Microsoft Office 2007 introduced the Ribbon as a _____ element.
a.User interface b.User Index
5.How many tabs are there in Ribbon in MS Word?
a.7 b.2

2. 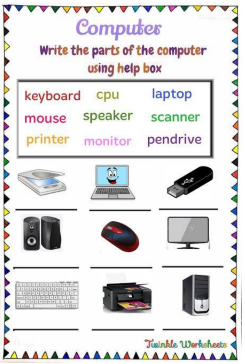

3. GUESS WHO I AM
1.I look like a TV - _____
2.I am the brain of the computer - _____
3. I use to print out the paper - _____
4. I use to listen sounds - _____
4.MATCH THE FOLLOWING

1.Input device	Function keys
2.Output device	0 to 9
3.F1 to F12	Monitor
4.Number keys	Arrow key
5.Direction keys	Mouse
6. Alphabet keys	A to Z